Name _____

1. Decompose 4 in two ways.

2. Decompose 7 in two ways.

3. What number is 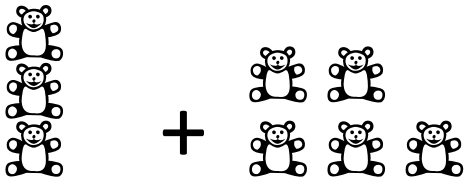 ? _____

4. What number is 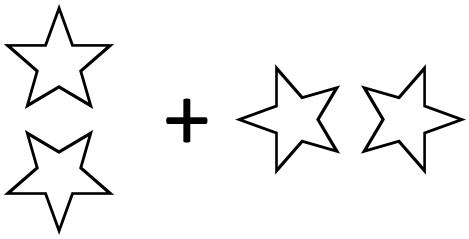 ? _____