Name_____

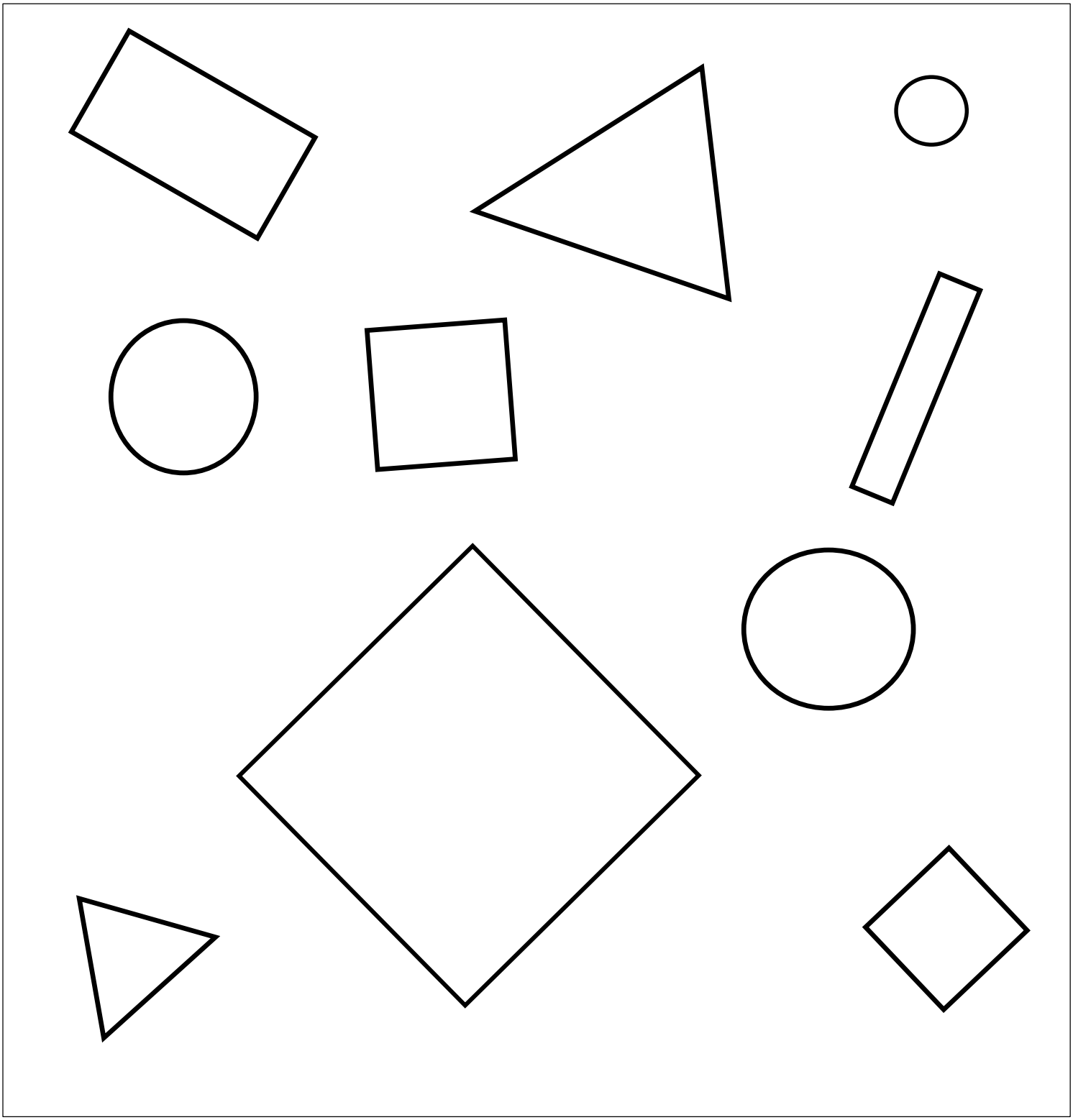

Color the **triangles** blue
Color the **rectangles** green

Color the **squares** red
Color the **triangles** yellow

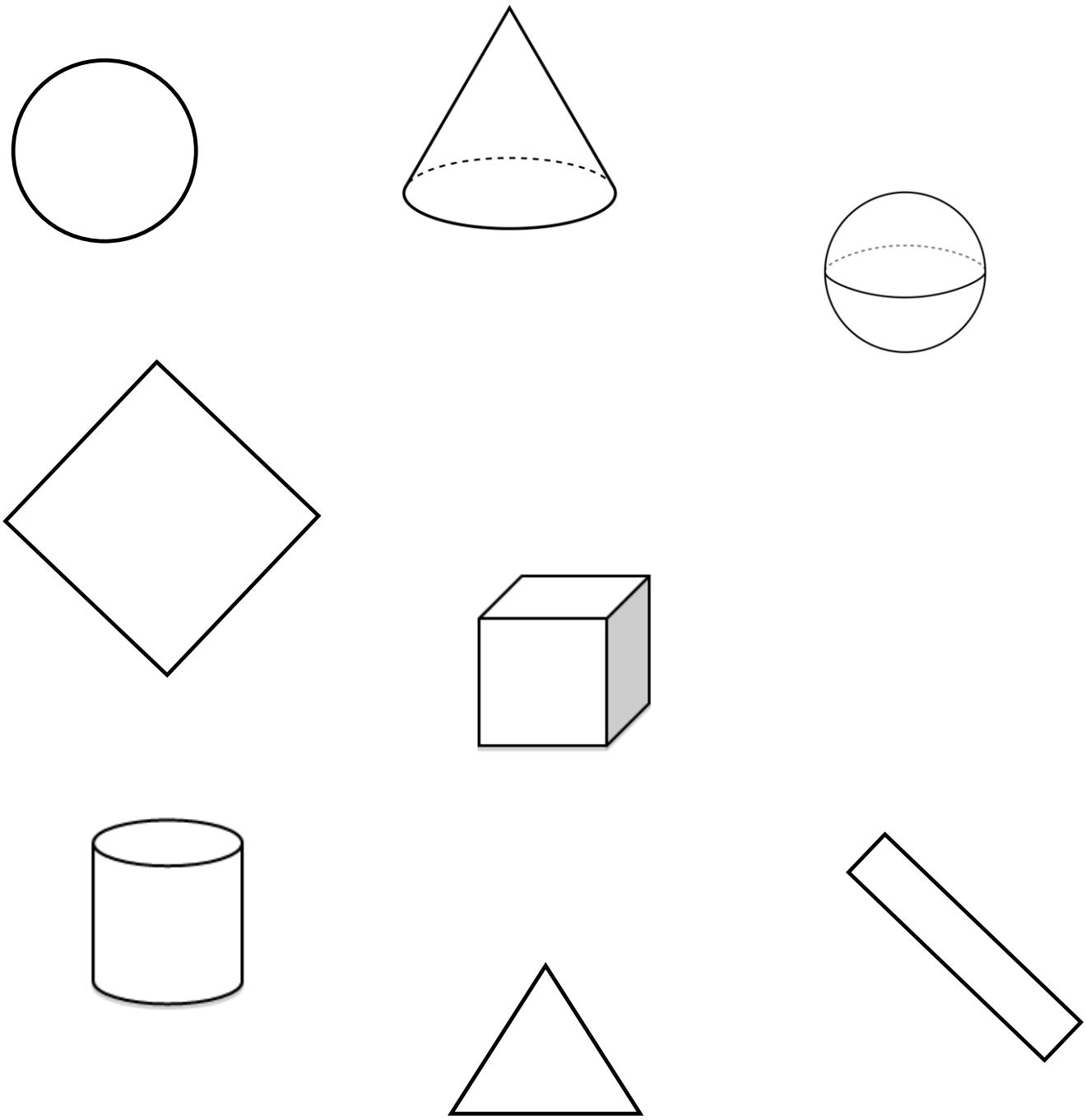

Put an **X** on the **three-dimensional shapes (solid)**
Circle the **two-dimensional shapes (flat)**

Teacher Instructions:

- You may read the directions to the student
- Give time for them to complete
- 1 point for each correct answer. (Total of 18 points possible)